NAME _____ DATE _____

SUBTRACTION

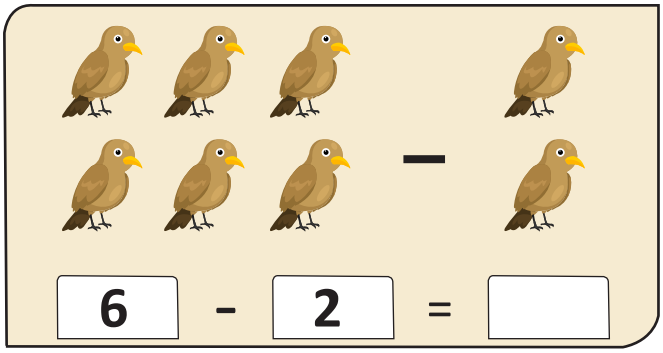

Find how many left in each box and write the correct number.

6 - 2 = ☐

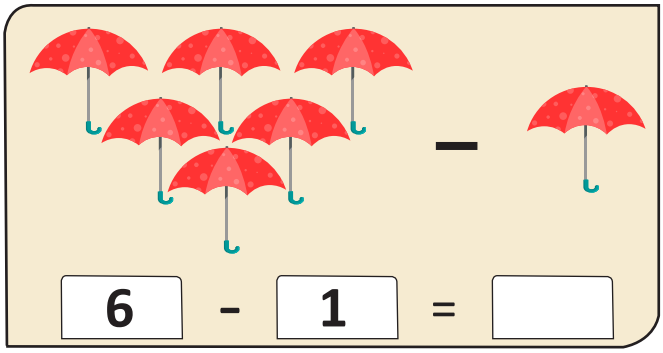

6 - 1 = ☐

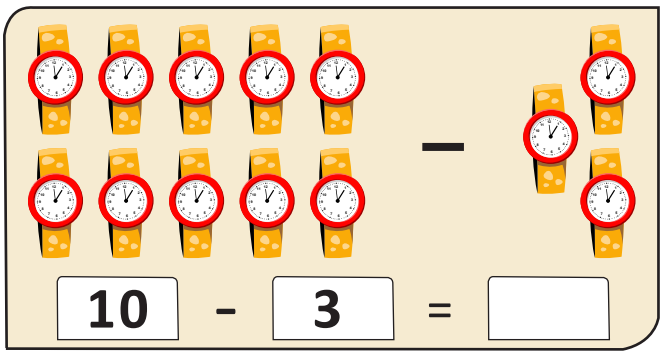

10 - 3 = ☐

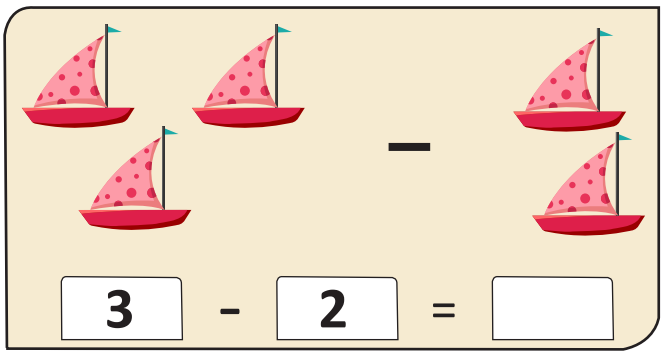

3 - 2 = ☐

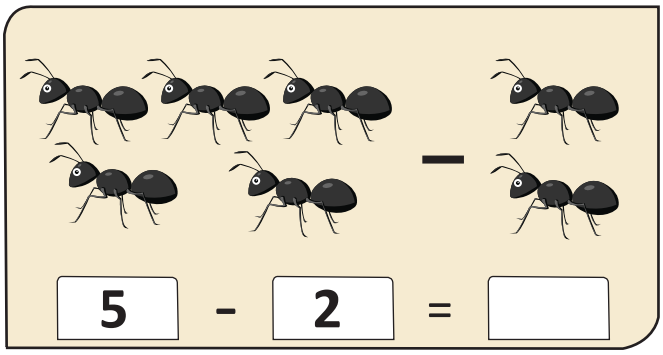

5 - 2 = ☐

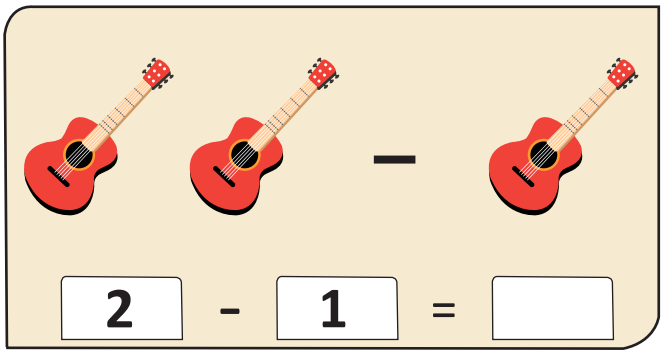

2 - 1 = ☐

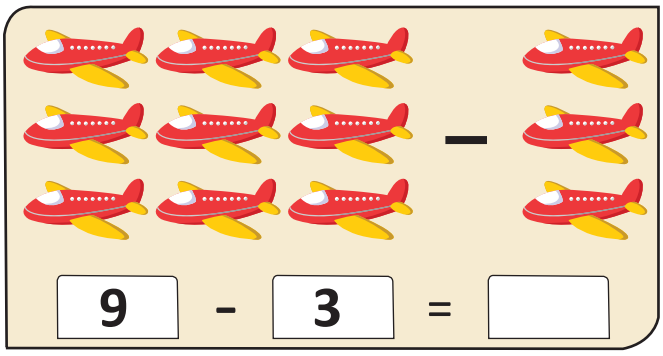

9 - 3 = ☐

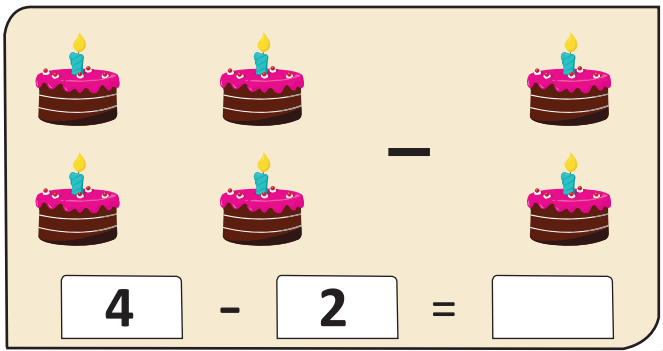

4 - 2 = ☐

edubuzzkids.com © 2013. All Rights Reserved.